Name: _____ **Unit 8:** Measurement (Area and Volume)

Date: _____ **Per:** _____ **Homework 3:** Area & Perimeter of Composite Figures

**** This is a 2-page document! ****

Directions: Find the area of each figure. Assume all lines that appear to be parallel are parallel. Round to the nearest tenth if necessary.

1.

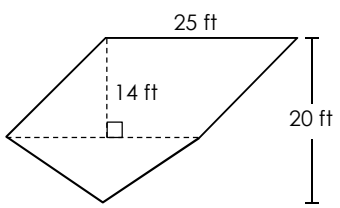

2.

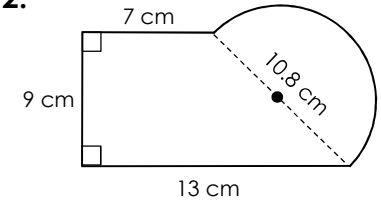

3.

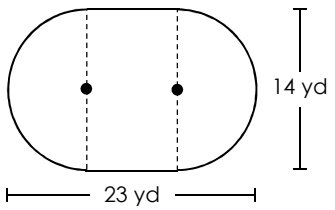

4.

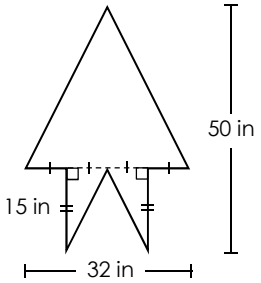

5.

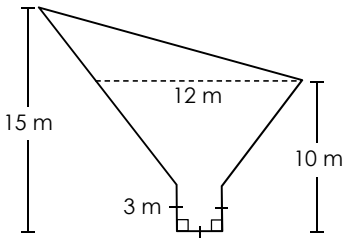

6.

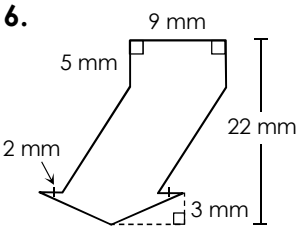

© Gina Wilson (All Things Algebra®, LLC), 2017

Directions: Find the area and perimeter of each figure. Assume all lines that appear to be parallel are parallel. Round to the nearest tenth if necessary.

Figure	Area	Perimeter
7. 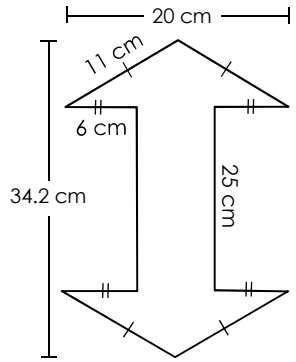		
8. 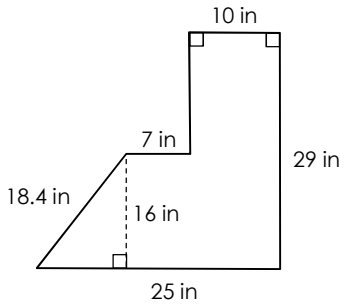		
9. 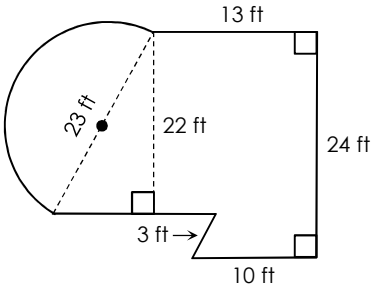		
10. 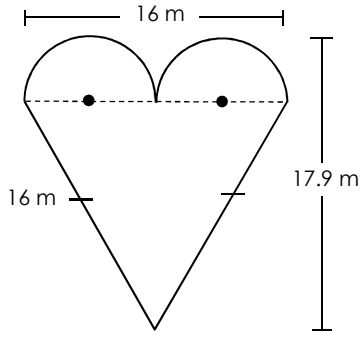		

© Gina Wilson (All Things Algebra®, LLC), 2017